CIRCLES Maths Week 1 – Thursday 7th January

Today it is subtraction using a number line. Remember to look carefully and be accurate in your counting. Use the picture stories to support your equations.

1)

First	Then	Now
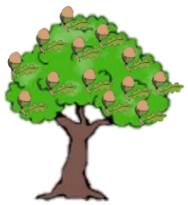	– 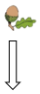	?

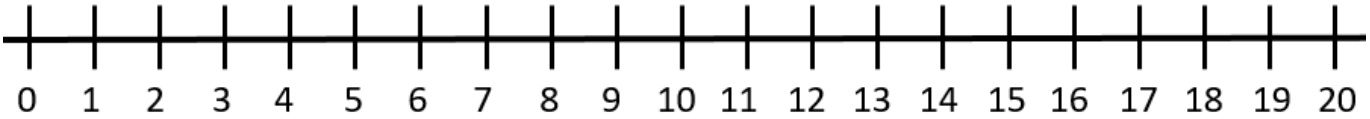

whole	subtract	part	is equal to	part
	–		=	

2)

First	Then	Now
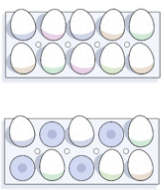	– 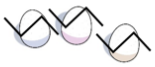	?

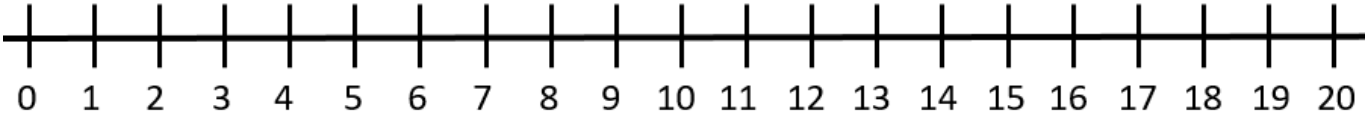

whole	subtract	part	is equal to	part
	–		=	

Mathematics Mastery

Copyright © Mathematics Mastery 2020

Key Learning: To subtract by counting back using a number line

3)

First	Then	Now
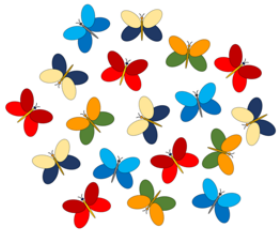	– 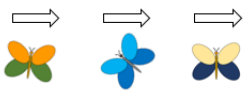	?

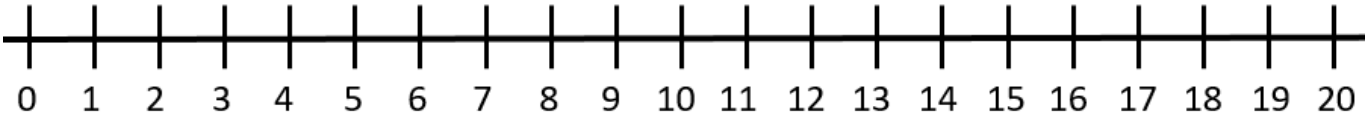

whole	subtract	part	is equal to	part
	–		=	

4)

First	Then	Now
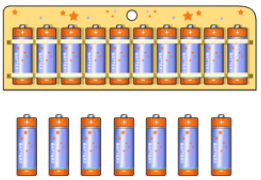	– 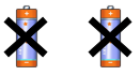	?

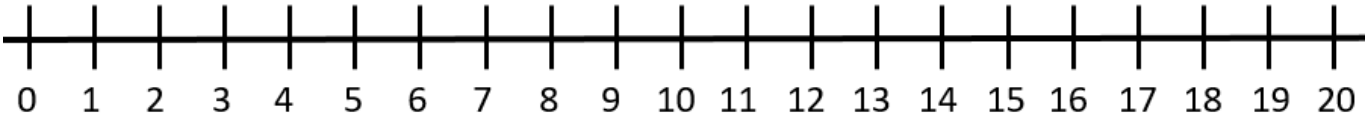

whole	subtract	part	is equal to	part
	–		=	

Copyright © Mathematics Mastery 2020