CIRCLES Maths Week 5 – Tuesday 2nd February

Task 1: Read each clock and write the time shown.

Use the word bank to help:

O'CLOCK **HALF PAST**

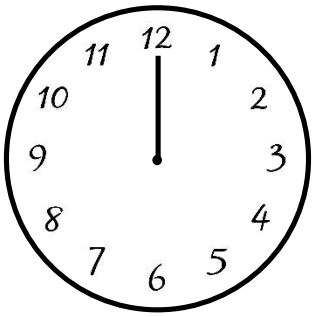	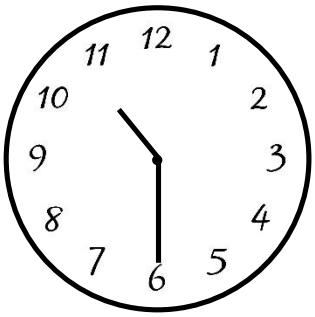
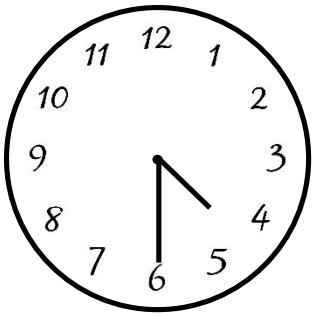	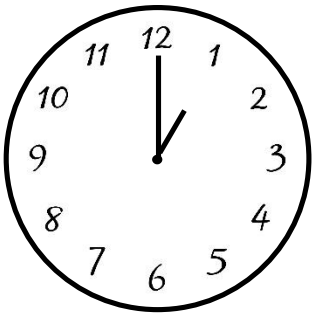
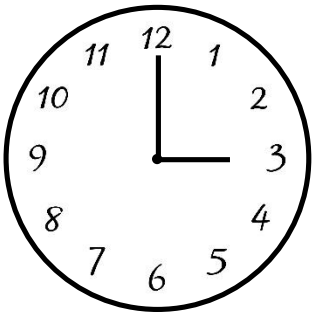	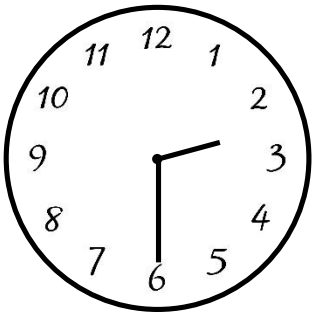
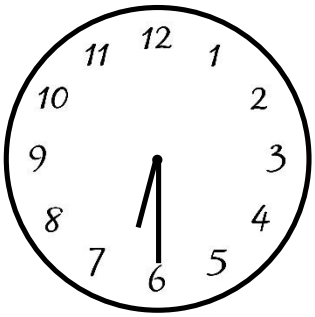	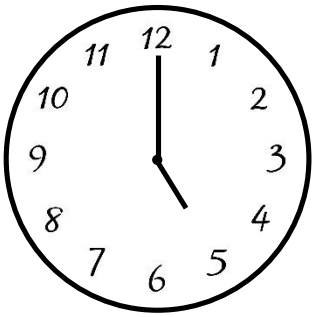
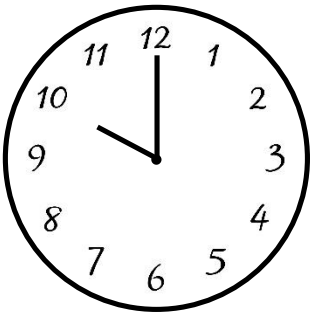	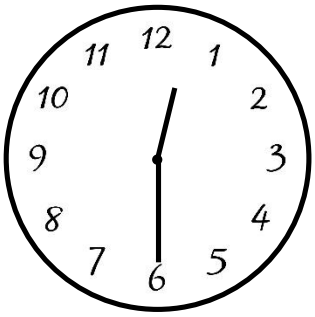

Mathematics Mastery

Copyright © Mathematics Mastery 2020

Task 2: Draw the hands on each clock and then write whether it is morning, afternoon and evening.

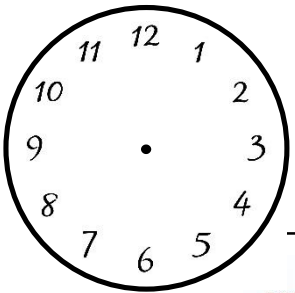

Breakfast

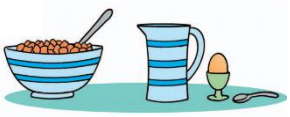

The time is _____

in the _____.

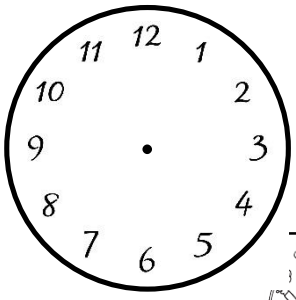

Playtime

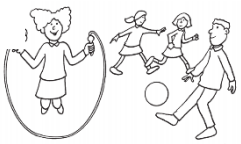

The time is _____

in the _____.

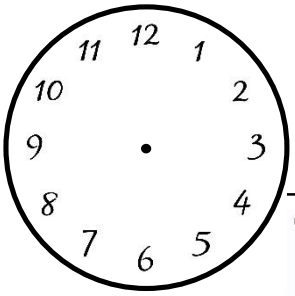

Home time

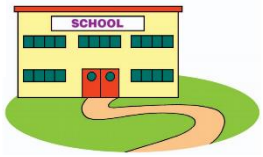

The time is _____

in the _____.

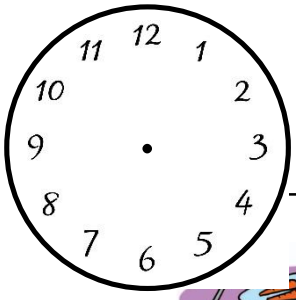

Dinner time

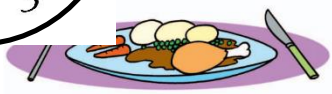

The time is _____

in the _____.

o'clock half past morning afternoon evening

Mathematics Mastery

Copyright © Mathematics Mastery 2020