


Tuesday 16th June


Task 1 - match the masses to the correct scale.

Task 2 - order the masses from smallest to largest





28 g

80 g



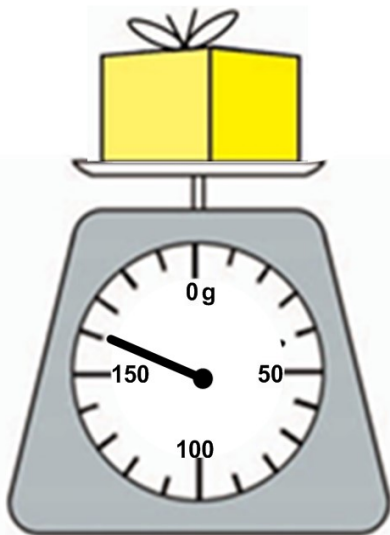



60 g

15 g



< < <

Task 3—record the weight of each parcel.


 g

 g

 g

 g

 g

>

 g

>

 g

>

 g

heaviest

lightest